Divide the shape in half.

Colour half the dots in each shape.

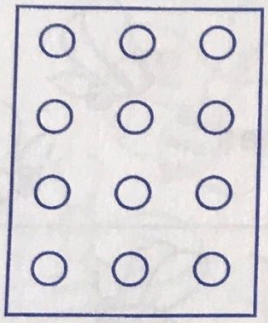

half of 12 = ☐

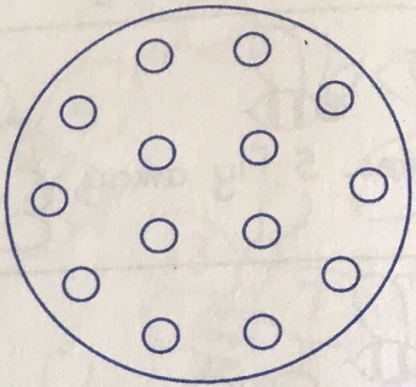

half of 14 = ☐

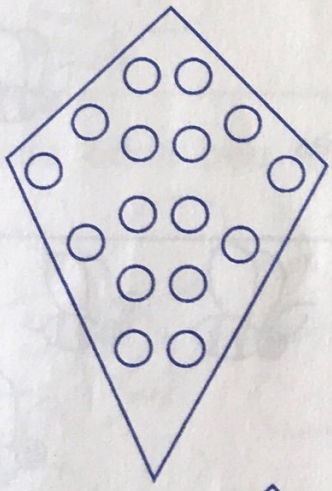

half of 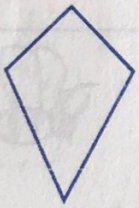 = ☐

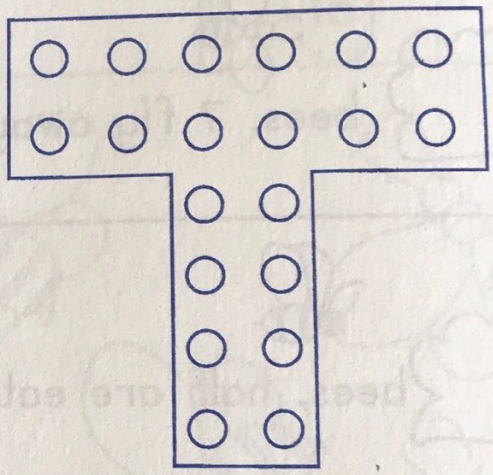

half of 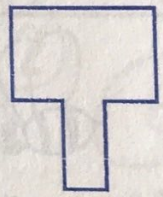 = ☐

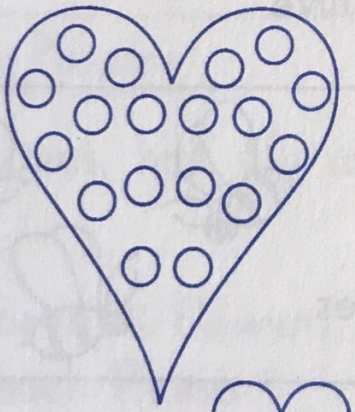

half of 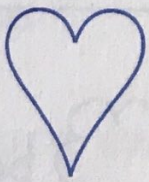 = ☐

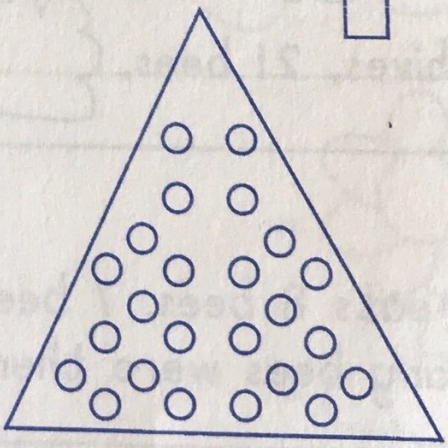

half of 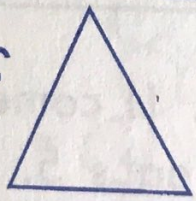 = ☐

Colour one quarter of the dots in each shape black.

Now do the if you dare on page 27.